Name : _____ Score : _____

ES1

Volume - Cone

Find the exact volume of each cone.

1)

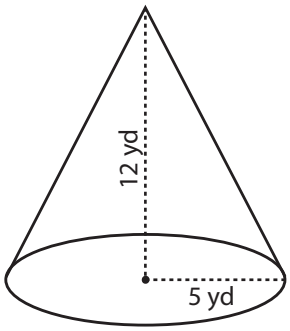

Volume = _____

2)

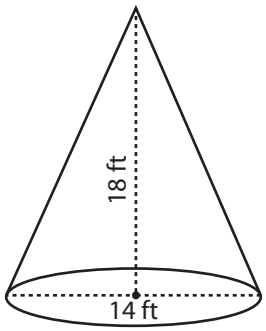

Volume = _____

3)

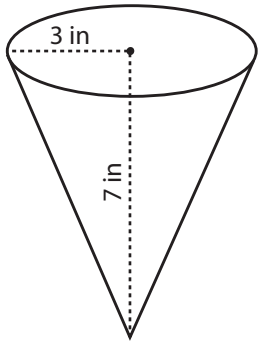

Volume = _____

4)

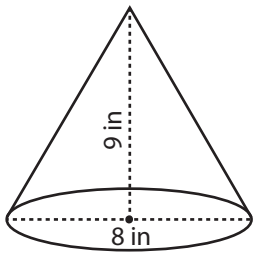

Volume = _____

5)

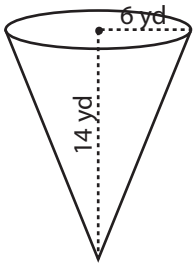

Volume = _____

6)

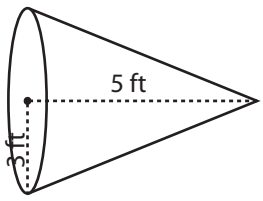

Volume = _____

7)

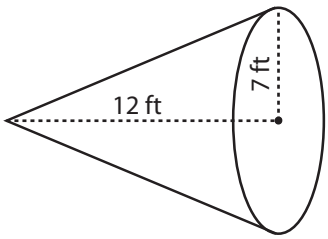

Volume = _____

8)

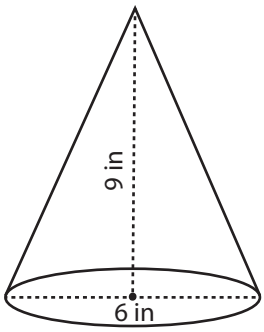

Volume = _____

9)

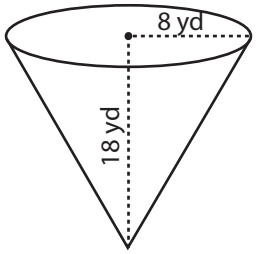

Volume = _____

10) A party hat has a diameter of 18 feet and a height of 25 feet. Find the volume of air it can occupy.

Volume = _____